2/13 MON

10.1 Naming Polygons

Regular Polygon – all sides are ≅ & all ∠s are ≅.

ex)

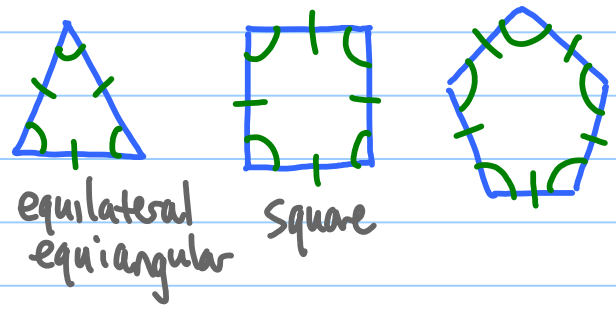

Convex vs. Concave

ex)

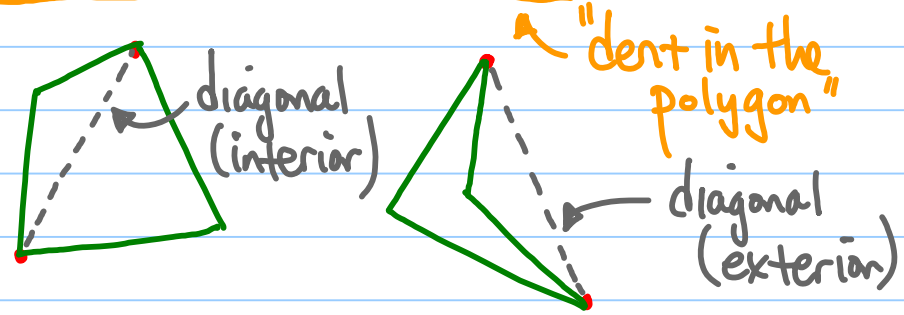

ex 1)

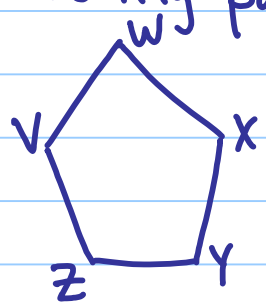

Identify polygon VWXYZ

→ Pentagon

→ ....looks regular

→ Consecutive & non-consecutive } sides & vertices
(next to)

ex 2) Draw...

a)

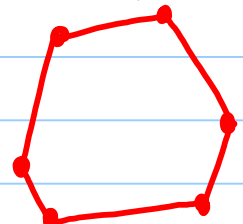

Convex hexagon

b)

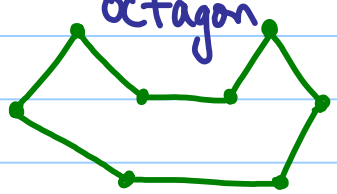

Concave octagon

c) Concave regular triangle

→ impossible