NAME _____ DATE _____ PERIOD _____

Skills Practice

Symmetry

***Determine whether each figure has line symmetry. If it does, draw all lines of symmetry. If not, write* no.**

1.

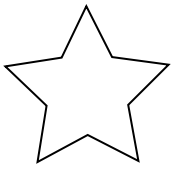

2.

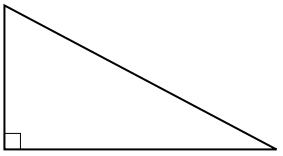

3.

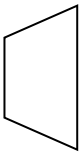

4.

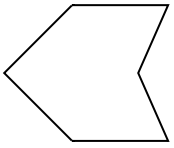

5.

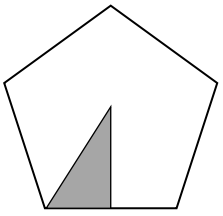

6.

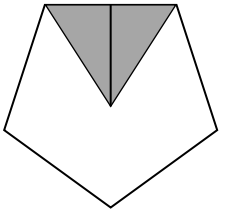

***Determine whether each figure has rotational symmetry. Write* yes *or* no.**

7.

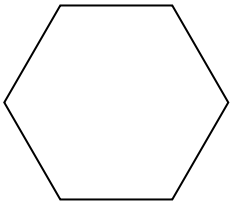

8.

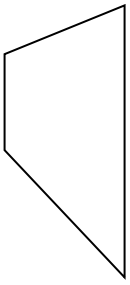

9.

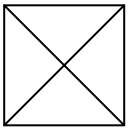

10.

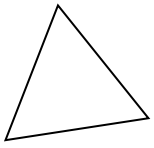

11.

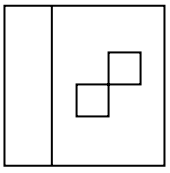

12.

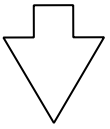