NAME _____ DATE _____ PERIOD _____

Skills Practice

Quadrilaterals

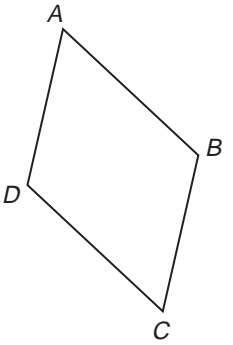

Refer to quadrilaterals ABCD and MNOZ.

Exercises 1 - 5

1. Name the side opposite $\overline{BC}$.
2. Name a side that is consecutive with $\overline{AB}$.
3. Name a pair of consecutive vertices in *ABCD*.
4. Name the vertex opposite *B*.
5. Name the two diagonals in *ABCD*.
6. Name a pair of consecutive angles in *MNOZ*.
7. Name the vertex opposite *O*.
8. Name the side opposite $\overline{MZ}$.
9. Name a side that is consecutive with $\overline{MN}$.
10. Name the diagonals in *MNOZ*.

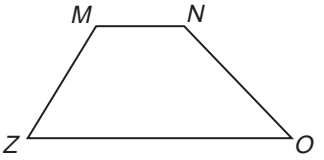

Exercises 6 - 10

Find the missing measure(s) in each figure.

11.

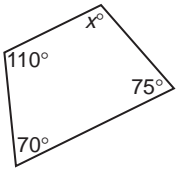

12.

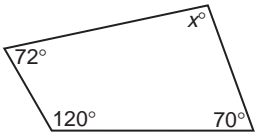

13.

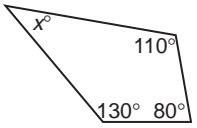

14.

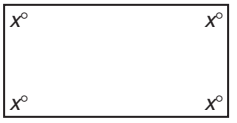

15.

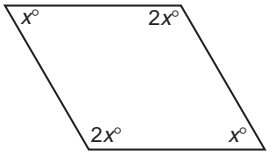

16.

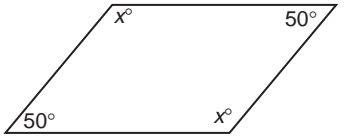