NAME _____ DATE _____ PERIOD _____

Skills Practice

Tests for Parallelograms

Determine whether each quadrilateral is a parallelogram. Write* yes *or* no*. If yes, give a reason for your answer.

1.

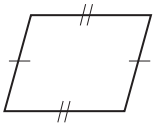

2.

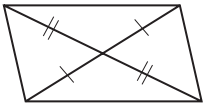

3.

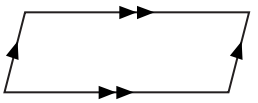

4.

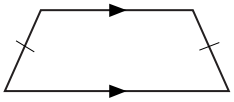

5.

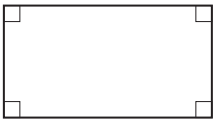

6.

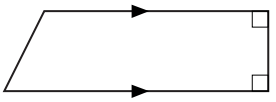

7.

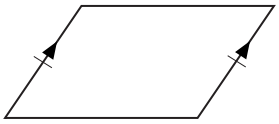

8.

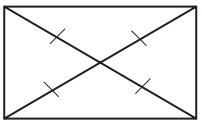

9.

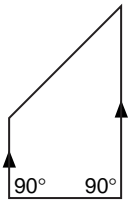

10.

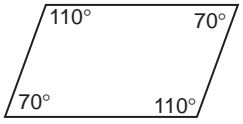

11.

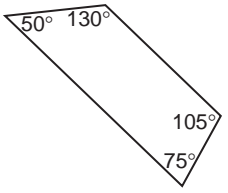

12.

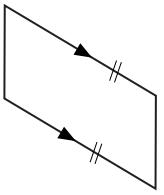